☺ 왼쪽에 있는 분수와 크기가 같은 분수가 되도록 색칠하고 분수를 쓰세요.

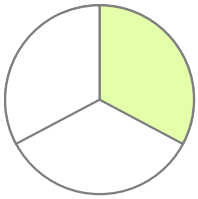

$\frac{1}{3}$

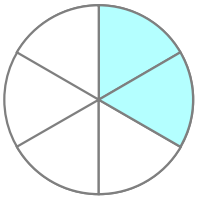

$\frac{2}{6}$

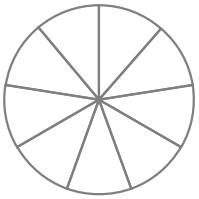

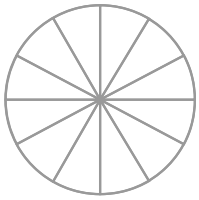

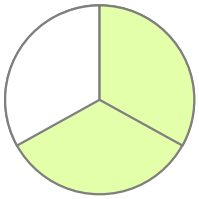

$\frac{2}{3}$

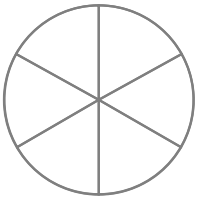

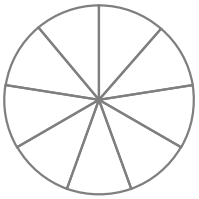

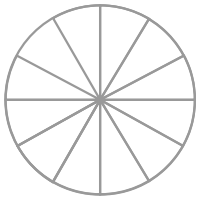

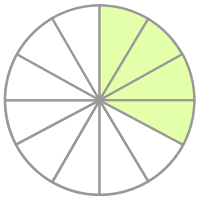

$\frac{4}{12}$

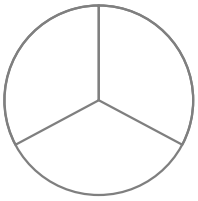

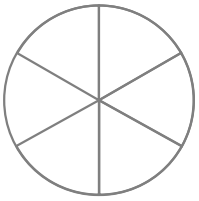

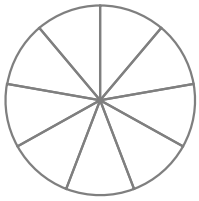

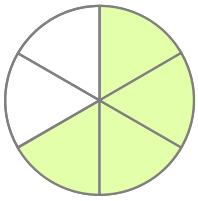

$\frac{4}{6}$

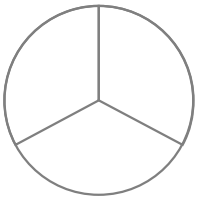

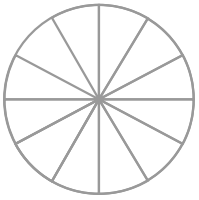

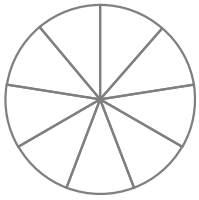

정답