☺ 왼쪽에 있는 분수와 크기가 같은 분수가 되도록 색칠하고 분수를 쓰세요.

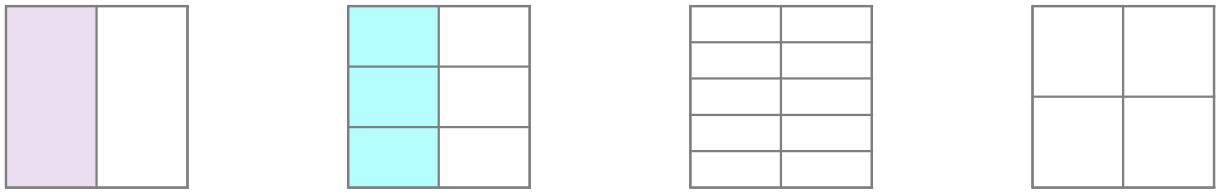

$\frac{1}{2}$ $\frac{3}{6}$

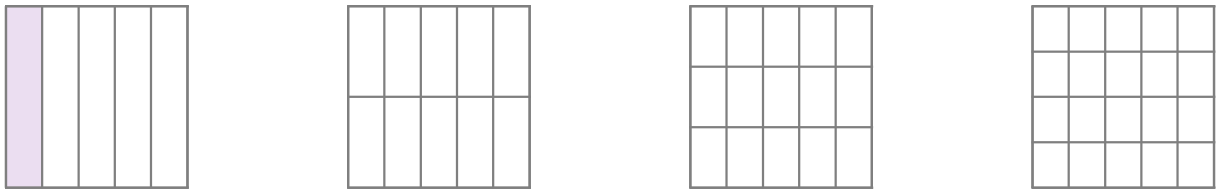

$\frac{1}{5}$

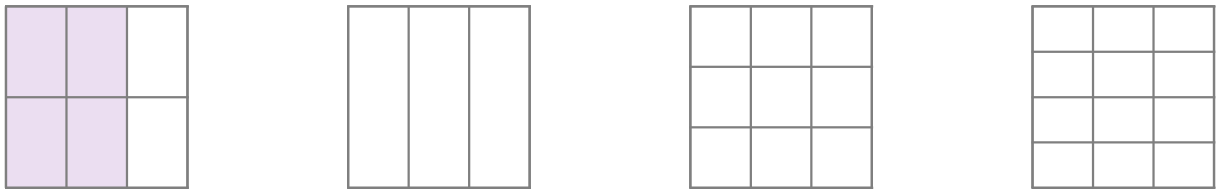

$\frac{4}{6}$

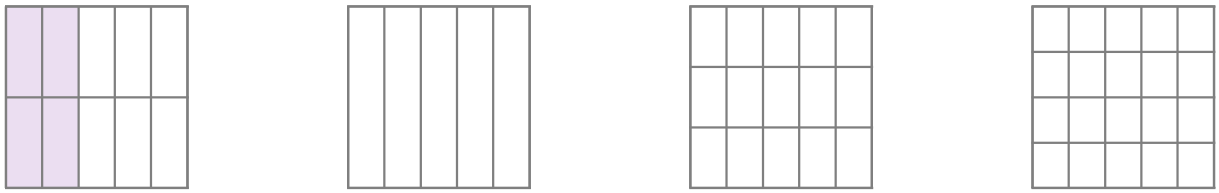

$\frac{4}{10}$

정답