☺ 왼쪽에 있는 분수와 크기가 같은 분수가 되도록 색칠하고 분수를 쓰세요.

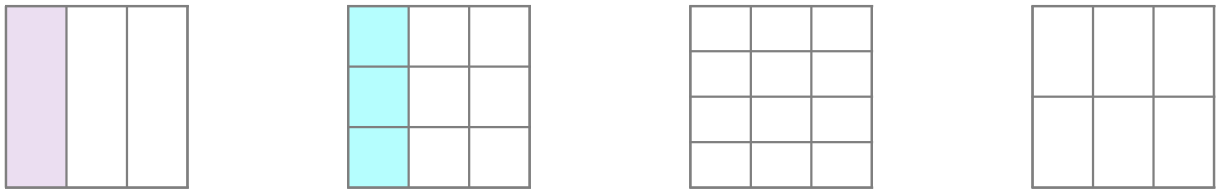

$\frac{1}{3}$ $\frac{3}{9}$

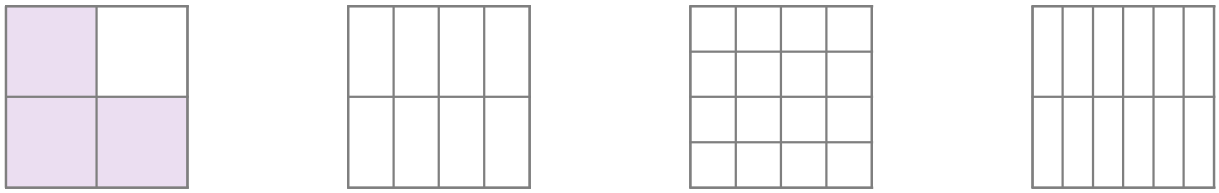

$\frac{3}{4}$

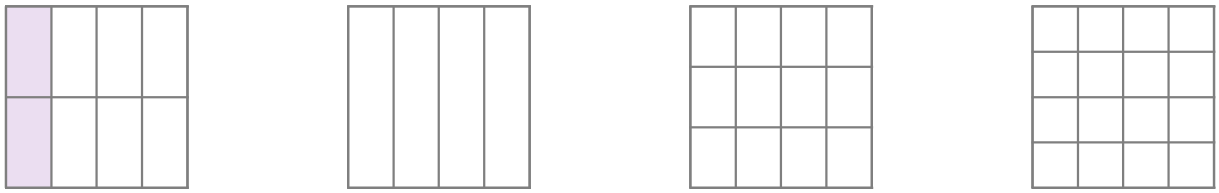

$\frac{2}{8}$

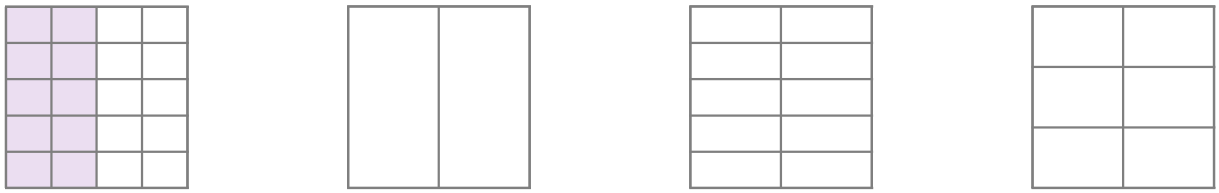

$\frac{10}{20}$

정답