☺ 주어진 길이의 선분을 표시하고 몇 cm인지 소수로 나타내세요.

3 mm 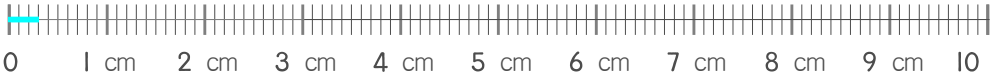

0.3 cm

8 mm 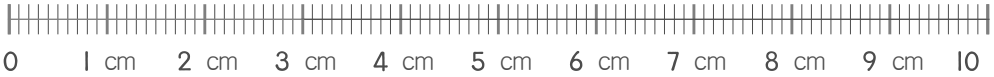

_____

15 mm 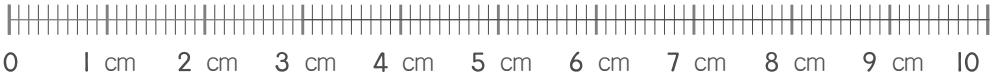

_____

19 mm 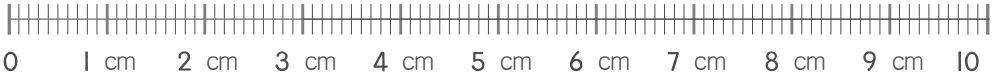

_____

21 mm 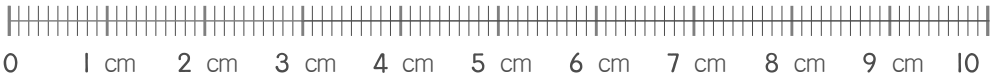

_____

27 mm 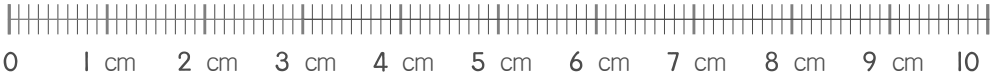

_____

46 mm 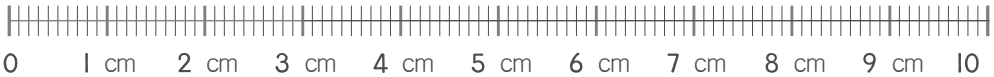

_____

62 mm 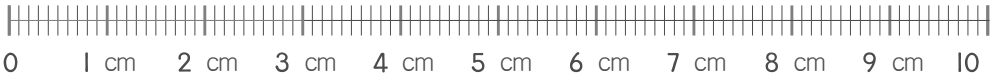

_____

74 mm 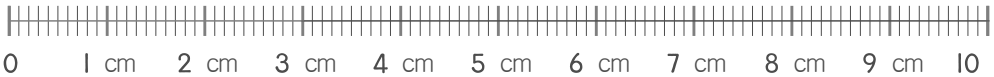

_____

98 mm 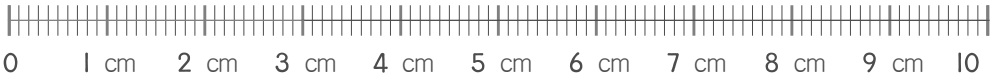

_____

정답