☺ 각도기를 이용하여 왼쪽 각도를 재어 보세요. 그리고 같은 각도의 각을 한 개 그리세요.

	각도	각 그리기
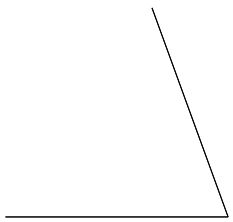	70°	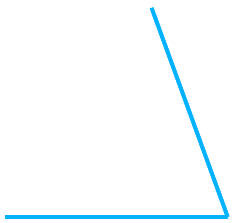
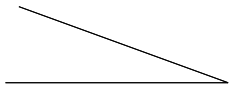		
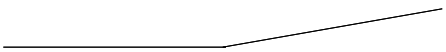		
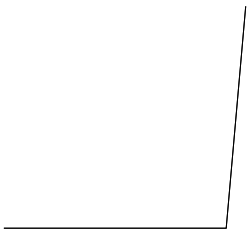		

정답