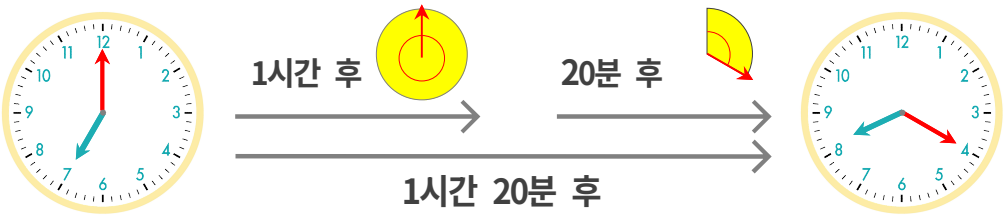

☺ 주어진 시각은 몇 시 몇 분인지 쓰세요. 그리고 몇 시간 몇 분 후의 시각을 쓰고, 시계에 나타내 보세요.

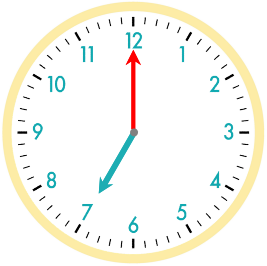

7시

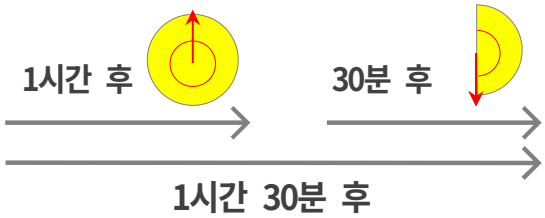

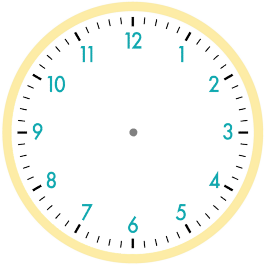

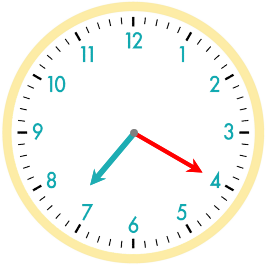

7시 20분

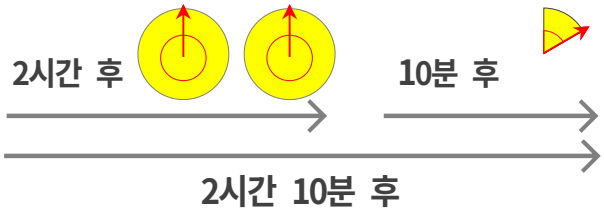

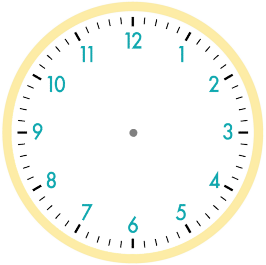

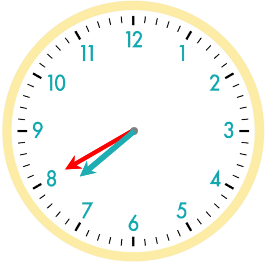

7시 40분

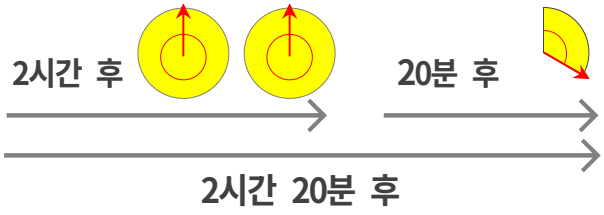

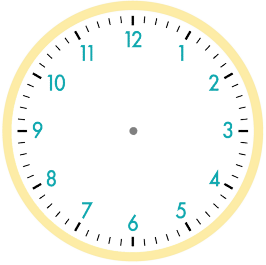

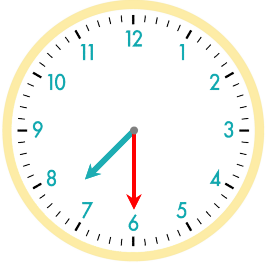

7시 30분

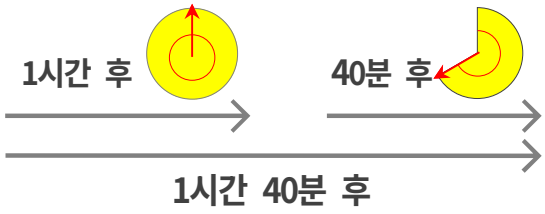

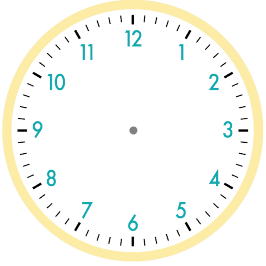

정답